Year 5 Homework A – 8th March 2024

Remember to also have a go at TTRS, Spelling Shed and Lexia (if you have it)! All links are on the class page.

Forgotten your login? Let me know!

Position and Direction

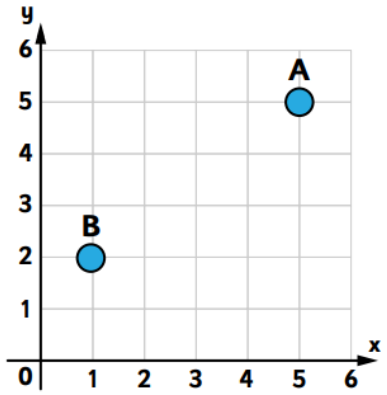

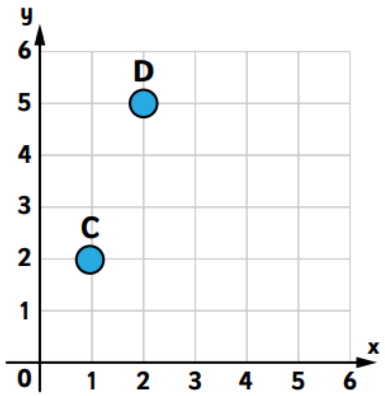

True or False?

a) Point A has been translated 3 left and 4 down to point B

b) Point C has been translated 1 right and 3 up to point D

Reasoning

Tennis balls are sold in packs of 36. The tennis club buy 23 packs.

What is the total amount of tennis balls?

		H	T	O
×				

Remember:
1. Multiply by the ones
2. Add a place holder zero
3. Multiply by the tens
4. Add your answers together

Multiplication

1) 64 x 7 =

		H	T	O
×				

2) 24 x 18 =

		H	T	O
×				

Remember:
1. Multiply by the ones
2. Add a place holder zero
3. Multiply by the tens
4. Add your answers together

Fractions

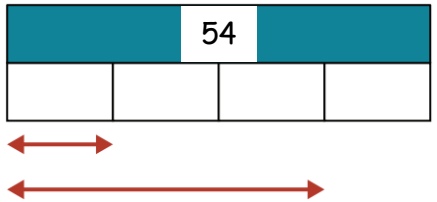

Find $\frac{3}{4}$ of 54.

Remember: Amount divided by the denominator, multiplied by the numerator.

Multiplication

6 x 4 = _____.

4 x 4 = _____.

12 x 4 = _____.

2 x 4 = _____.

10 x 8 = _____.

12 x 8 = _____.

1 x 8 = _____.

7 x 8 = _____.

121 ÷ 11 = _____.

77 ÷ 7 = _____.

55 ÷ 55 = _____.

99 ÷ 1 = _____.