Name: _____

Year 2 homework 05.10.23
Return by 12.10.23

What number is the Rekenrek showing? (beads on the left)

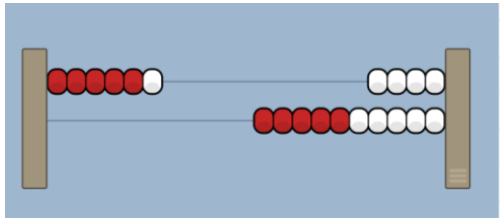

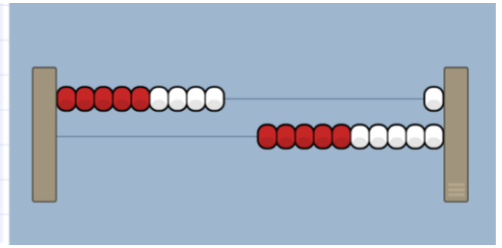

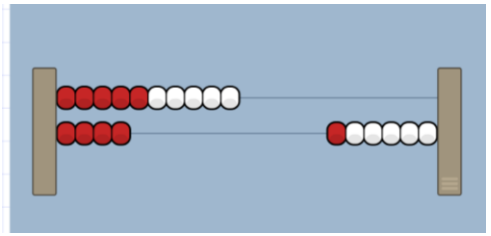

Fill in the missing numbers on the number lines

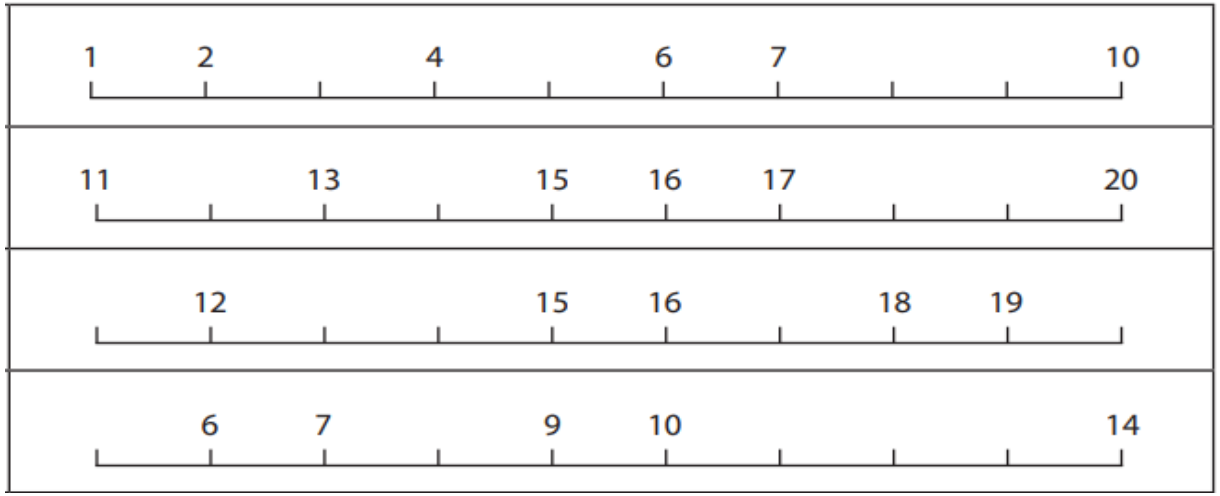

Complete the table (first has been done for you)

Tens	Ones	Number
1	3	13
7		75
2	2	
	6	56
9		99

Time

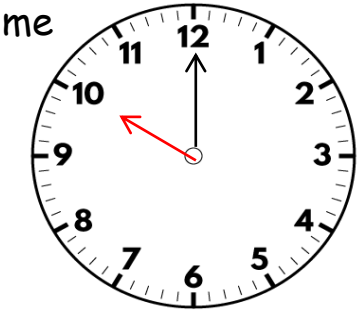

What time is the clock showing?

Complete t

The pat

_____